Graph
Reading Bar Graphs
Math Worksheet 4

Name: **ANSWER KEY**

Read the bar graph and write how many of each gardening tool are there.

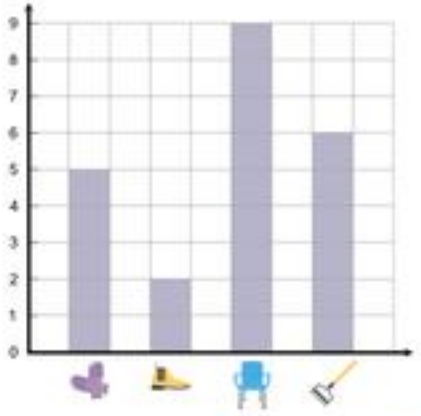

= 5 = 2 = 9 = 6

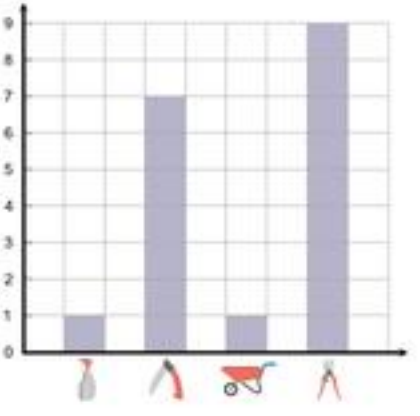

= 1 = 7 = 1 = 9

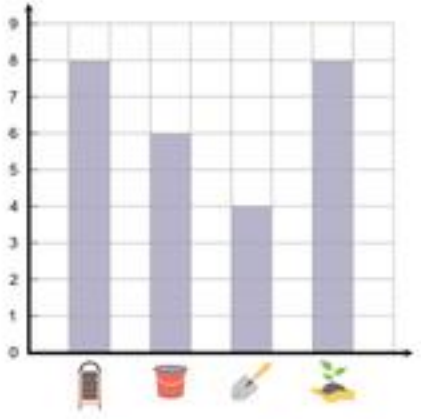

= 8 = 6 = 4 = 8

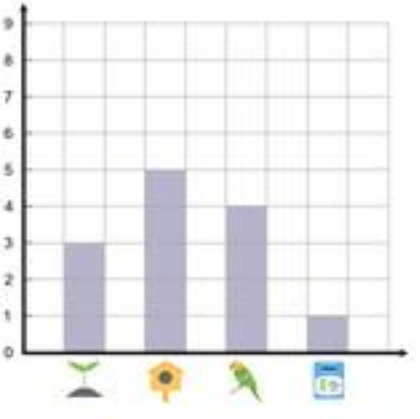

= 3 = 5 = 4 = 1

Copyright © DadsWorksheets, LLC
These Math Worksheets are provided for personal, homeschool or classroom use.
DadsWorksheets.com