Name: _____

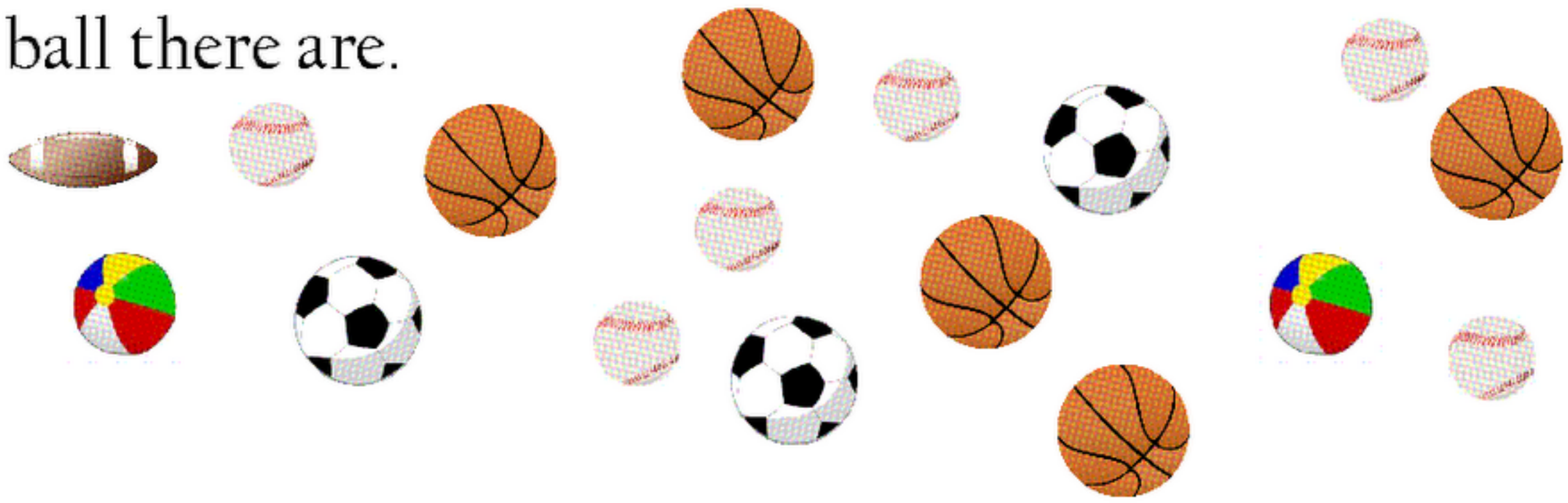

Make a bar graph to show how many of each type of ball there are.

	Number of Balls				
6					
5					
4					
3					
2					
1					
0					
	Beach Ball 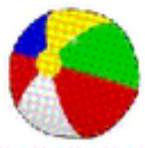	Foot Ball 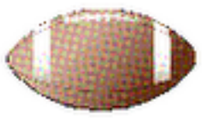	Soccer Ball 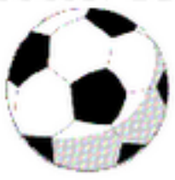	Base Ball 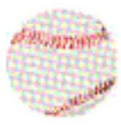	Basket Ball 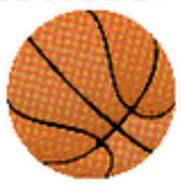

1. How many Beachballs are there? ☐

2. How many Basketballs and Baseballs are there in all? ☐

3. How many more Baseballs are there than Footballs? ☐