Problem Solving Map

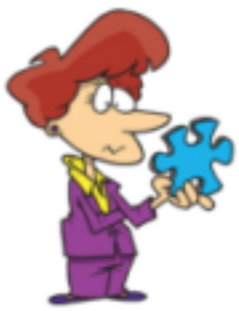

What's the problem?

What are three ways you could solve this problem?

Solution #1	Solution #2	Solution #3

What are possible consequences of each solution?

Consequence #1	Consequence #2	Consequence #3

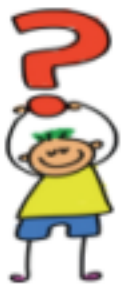

Which solution has the best consequences? (Circle One)

Solution #1, #2, #3

Why did you pick that solution?

Copyright © 2018 Speech Therapy Store All Rights Reserved