Name _____

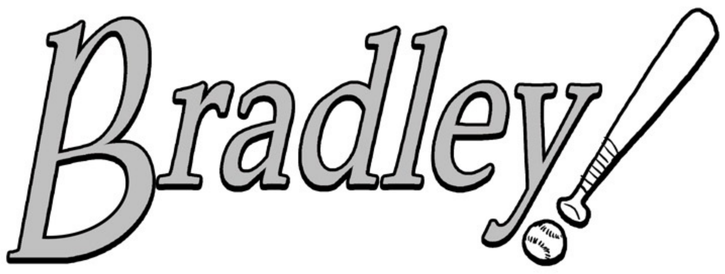

Directions: Circle the fraction that shows what part of each set is shaded.

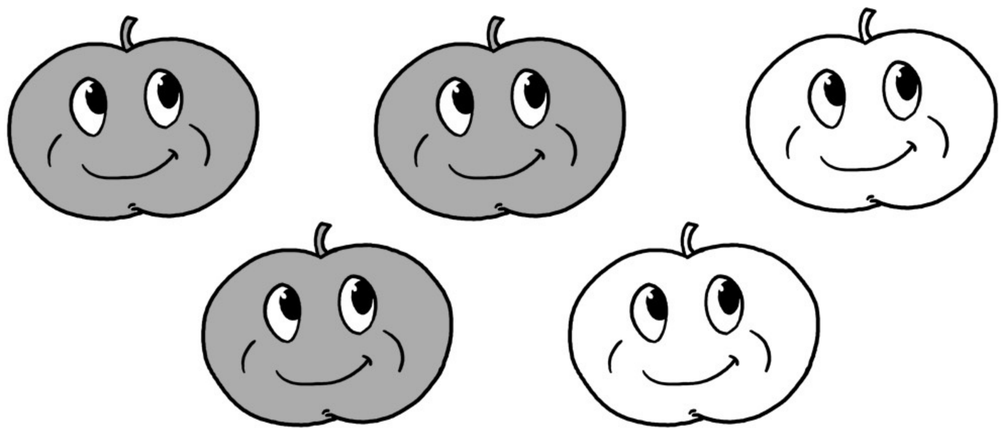

$\frac{3}{5}$ $\frac{1}{5}$ $\frac{2}{5}$

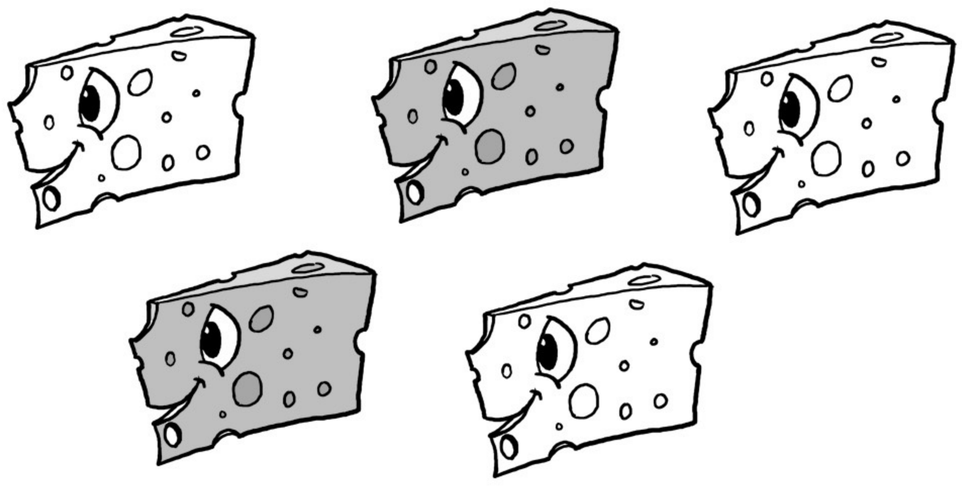

$\frac{4}{5}$ $\frac{2}{5}$ $\frac{3}{5}$

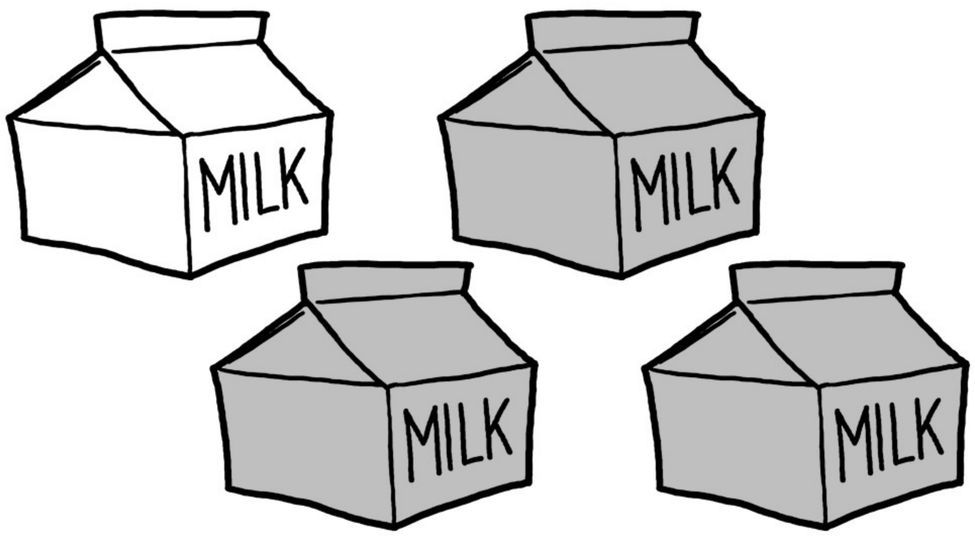

$\frac{1}{4}$ $\frac{2}{4}$ $\frac{3}{4}$

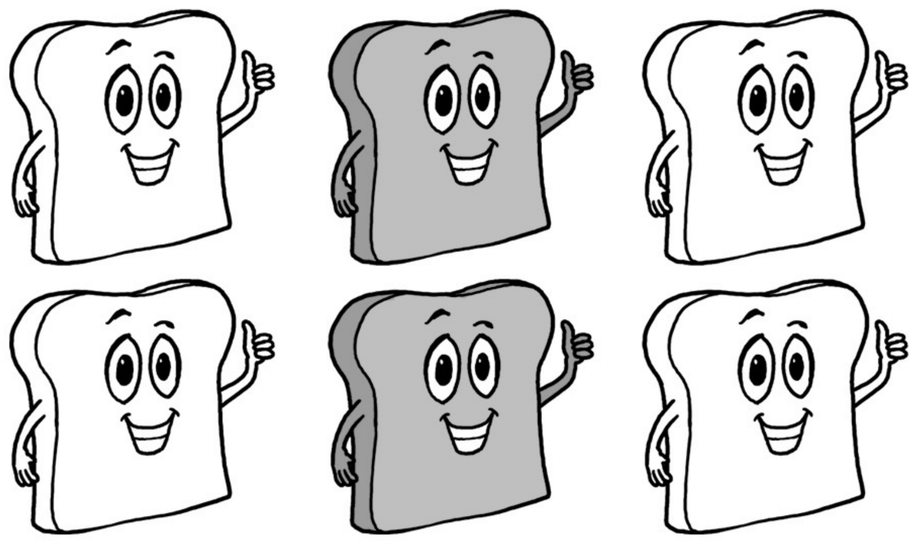

$\frac{3}{6}$ $\frac{4}{6}$ $\frac{2}{6}$

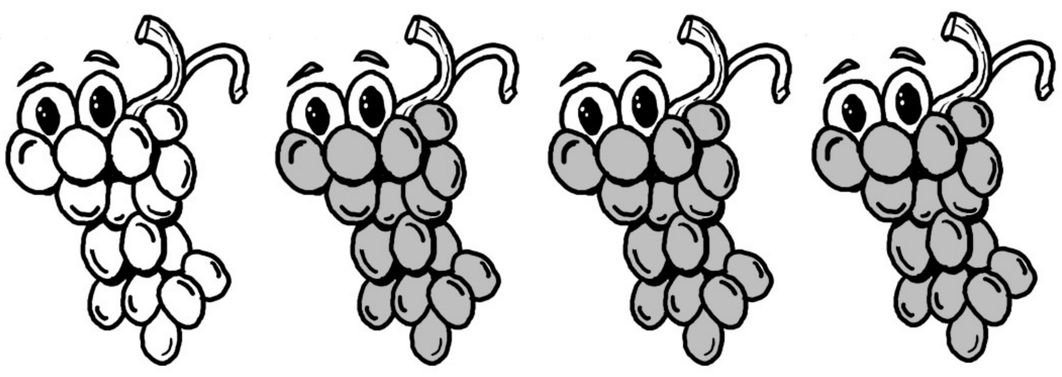

$\frac{1}{4}$ $\frac{2}{4}$ $\frac{3}{4}$

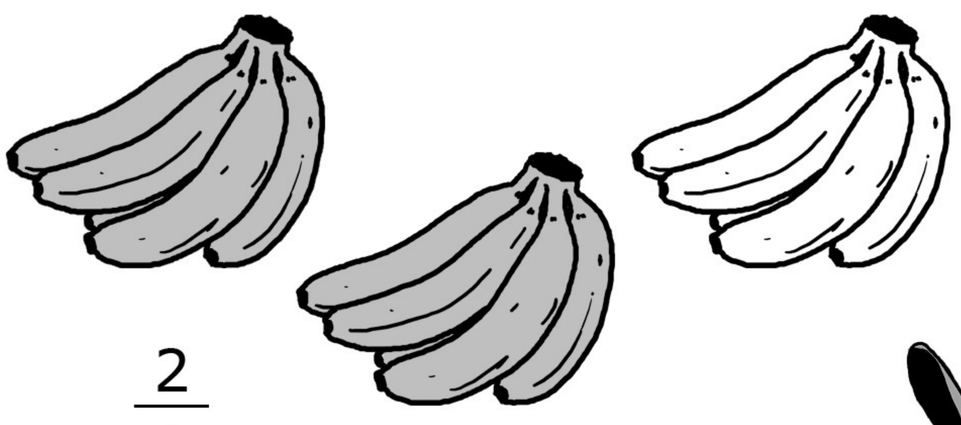

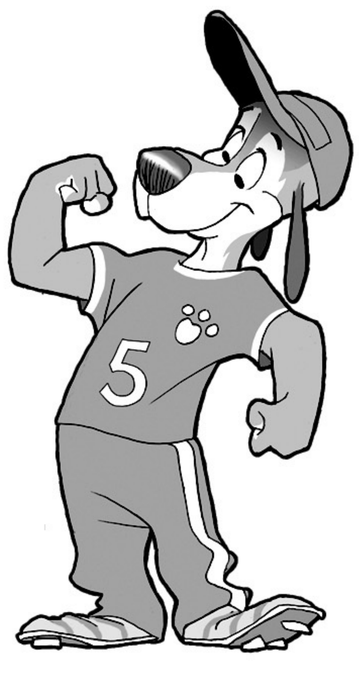

$\frac{2}{3}$

$\frac{3}{3}$ $\frac{1}{3}$