Name: _____

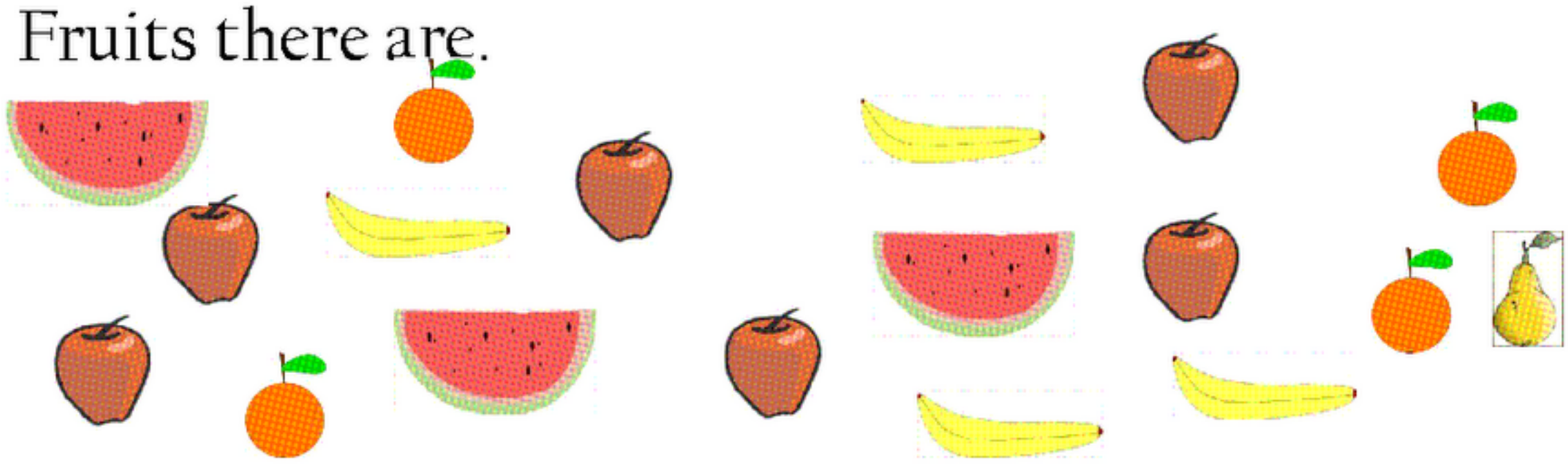

Make a bar graph to show how many of each type of Fruits there are.

	Number of Fruits				
6					
5					
4					
3					
2					
1					
0					
	Apple 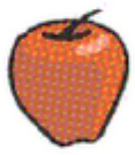	Orange 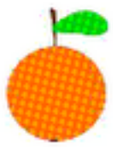	Banana 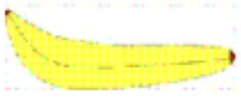	Water melon 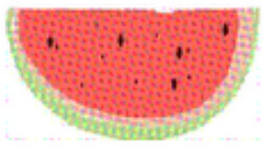	Pear 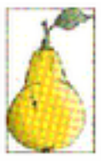

1. How many are oranges there?
2. How many Banana and Pears are there in all?
3. How many more Apples are there than Banana?

www.kidzsheets.com