10 x 10 Grids

Student Name: _____ Math Section: _____

1

2

3

4

5

6

7

8

9