Name: _____

Directions: Complete the addition sentence using the ten frame.

Let's Make **Ten**

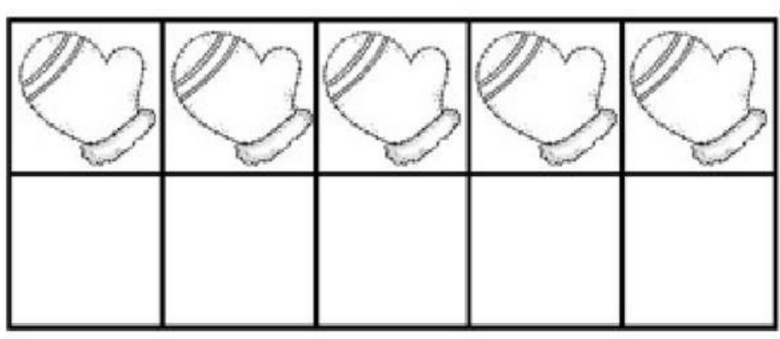

____ + ____ = 10

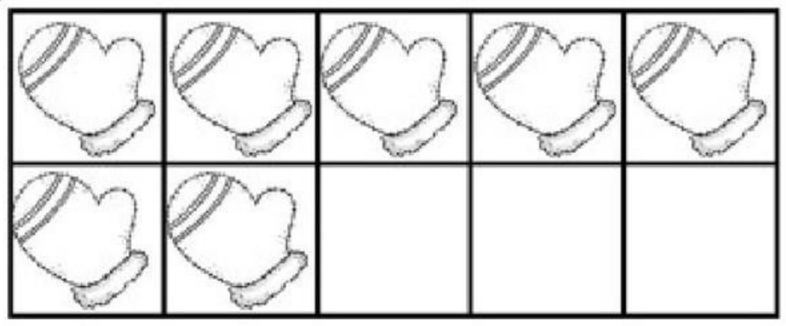

____ + ____ = 10

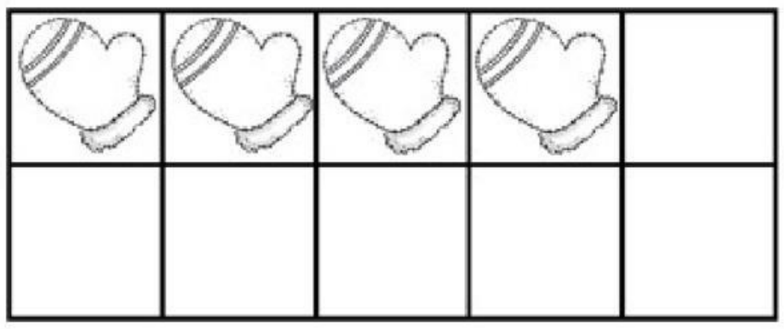

____ + ____ = 10

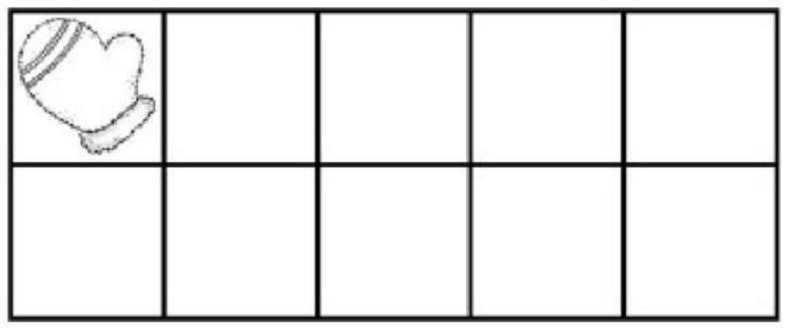

____ + ____ = 10

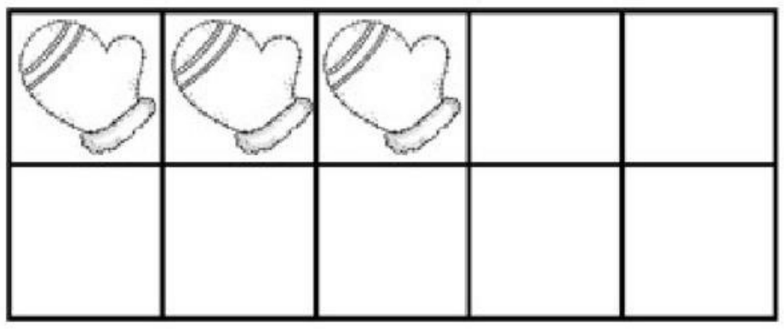

____ + ____ = 10

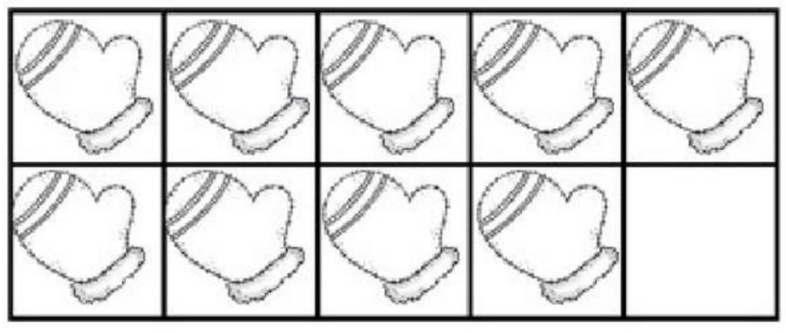

____ + ____ = 10

The Printable Princess